Name: _____

10 Club A

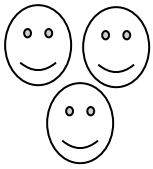

5

3

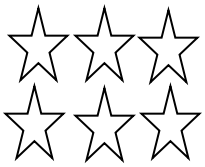

6

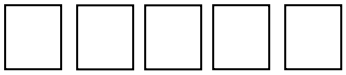

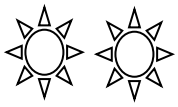

2

2 + 6 =	5 + 5 =
1 + 4 =	8 + 1 =
7 + 3 =	3 + 4 =

Name: _____

10 Club A

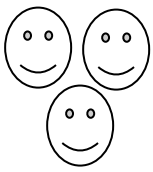

5

3

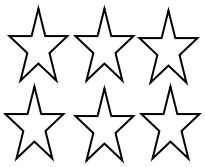

6

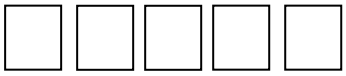

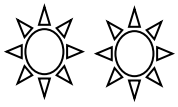

2

2 + 6 =	5 + 5 =
1 + 4 =	8 + 1 =
7 + 3 =	3 + 4 =